Maths Période 5
Partages d'objets manipulables

1

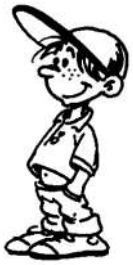

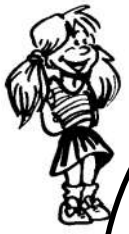

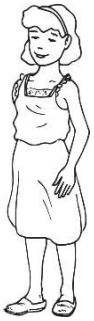

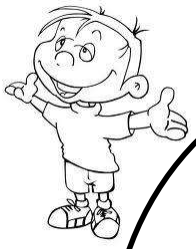

Tu as reçu 16 gommettes. Partage les entre les 4 enfants.

2

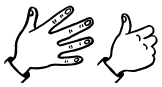

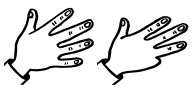

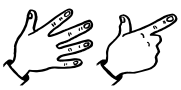

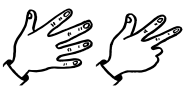

Ecris le nombre de doigts.

reverse.maitresseautableau.eklablog.com